Solving Problems Involving Percents with Decimal Squares & Visual Method

Show how to determine each answer using decimal squares and the visual method.

1.

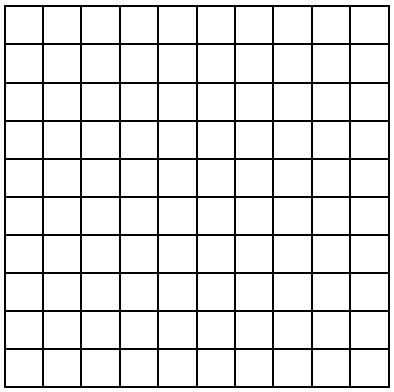

What is 15% of 200?

2.

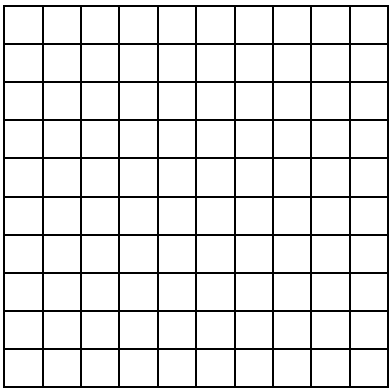

60 is 20% of what number?

3.

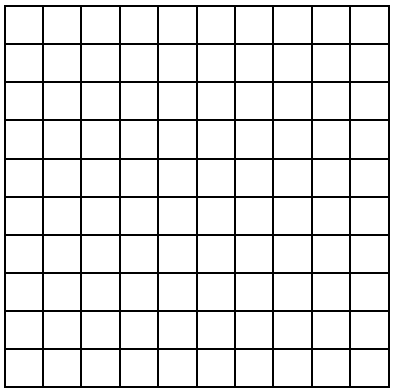

18 is what percent of 60?

4.

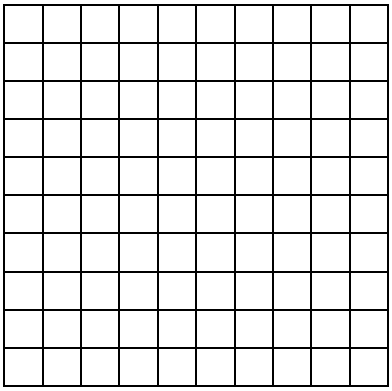

What is ½% of 60?