CONVEX POLYGON

Concept Formation Task

Examples (Yes)

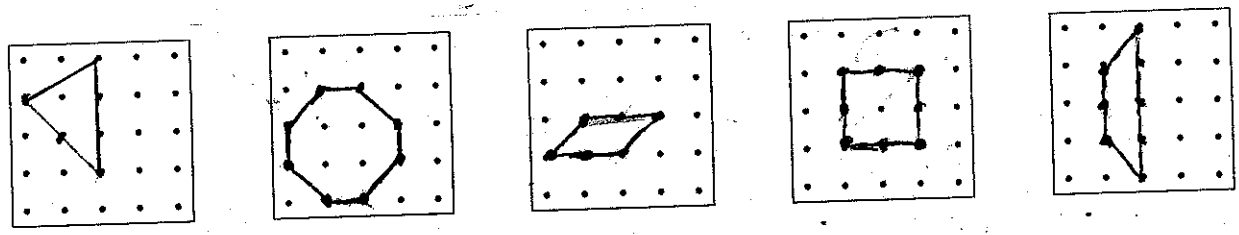

Nonexamples (No)

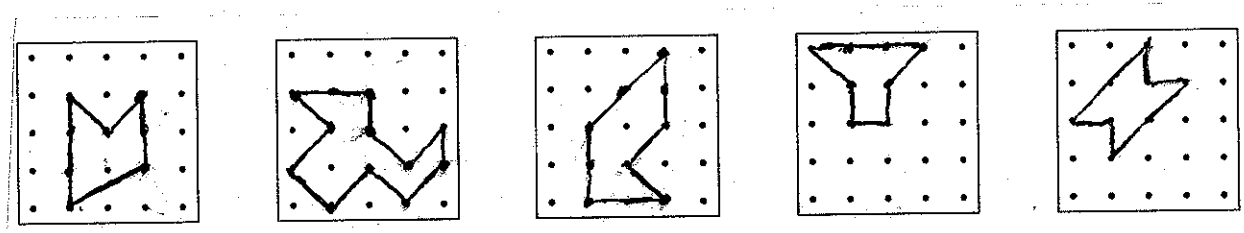

Which one is?

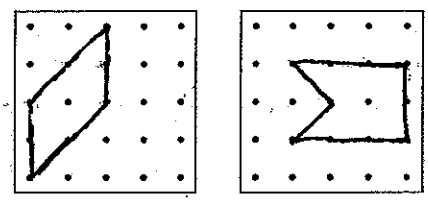

Draw one.

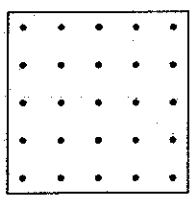

Name the concept and give a definition.